Regular polyhedra

Name _____ **Date** _____

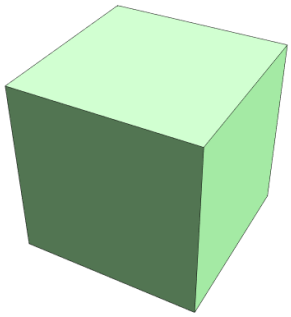

Recognize a regular polyhefron, and say which regular indicate polyhedron servers as a dual for this one?

(1)

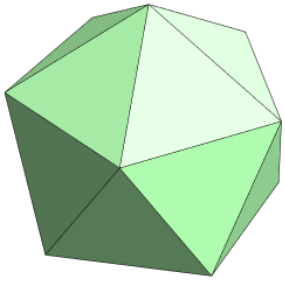

(2)

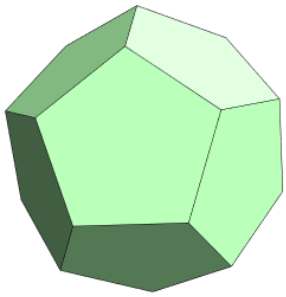

(3)

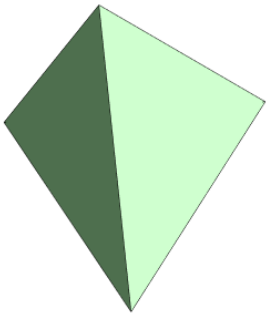

(4)

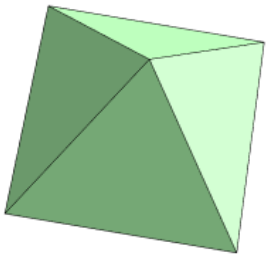

(5)

Answers

Recognize a regular polyhefron, and say which regular indicate polyhedron servers as a dual for this one?

	Name of the polyhedron		*Dual polyhedron*	
(1)	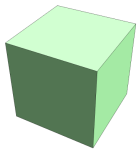	Cube	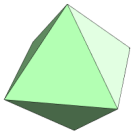	Octahedron
(2)	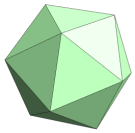	Icosahedron	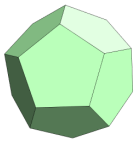	Dodecahedron
(3)	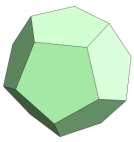	Dodecahedron	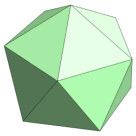	Icosahedron
(4)	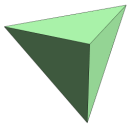	Tetrahedron	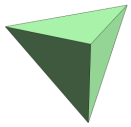	Tetrahedron
(5)	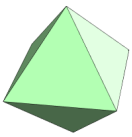	Octahedron	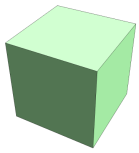	Cube